Ariketa gehigarriak **1.urtea**

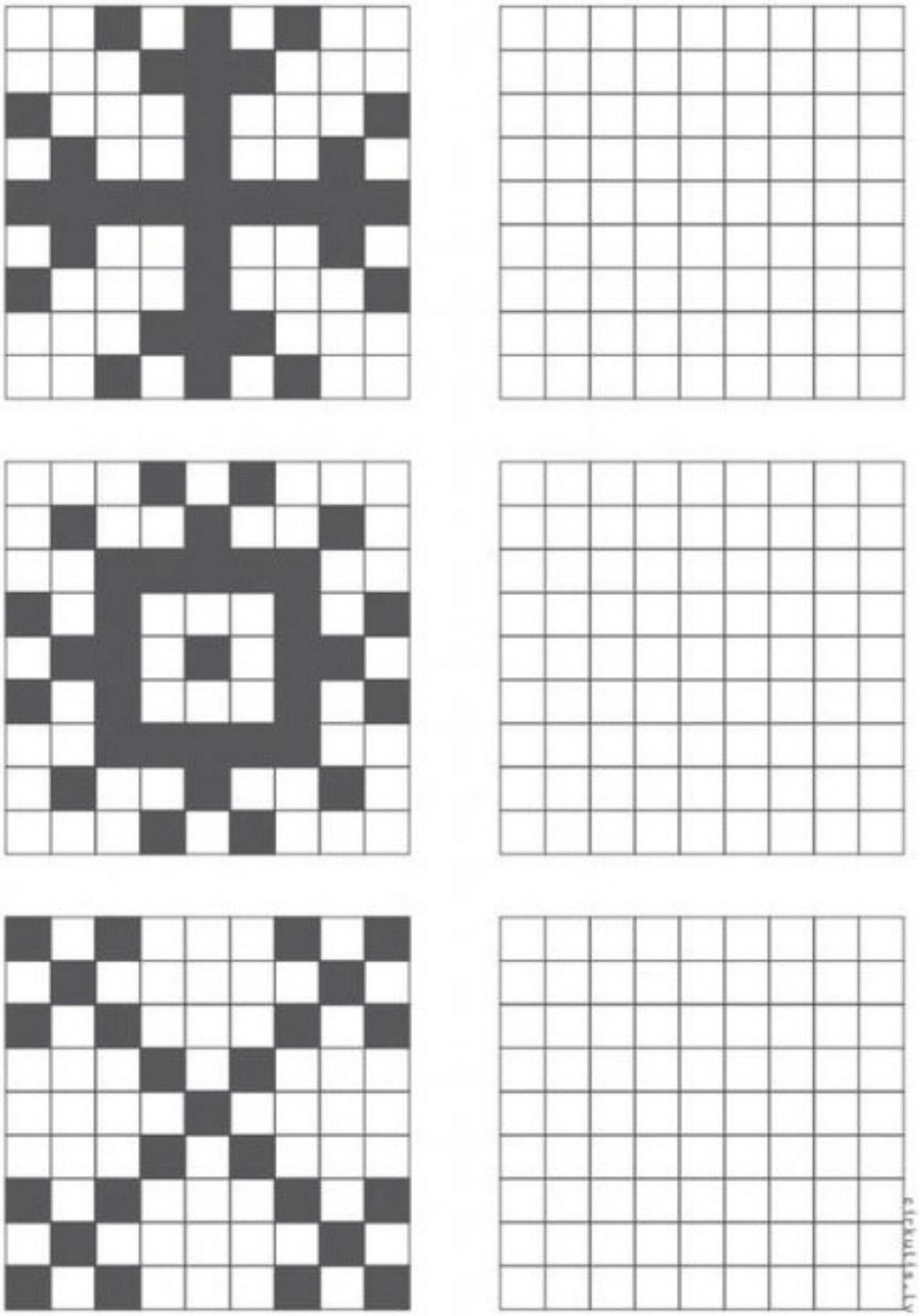

Modeloa bezala margo ezan/k (hire hautuko koloreekin).

Gehiketen gurutzegrama osa ezan/k.

3	+	2	=					+	4	=	8
				+			+				
				1			5		6		
				=			=		+		
		3			+		=		2		
		+				+			=		
		2					+		=		
		=				=		+			
			+		=	7			+		=	7
				+				=		+		
				6	+		=	9		4		
				=						=		
4	+		=	8			+	3	=			
		+				+						
		2				5						
		=				=						
			+		=							

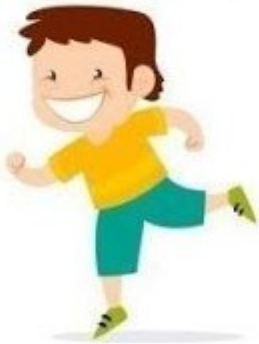

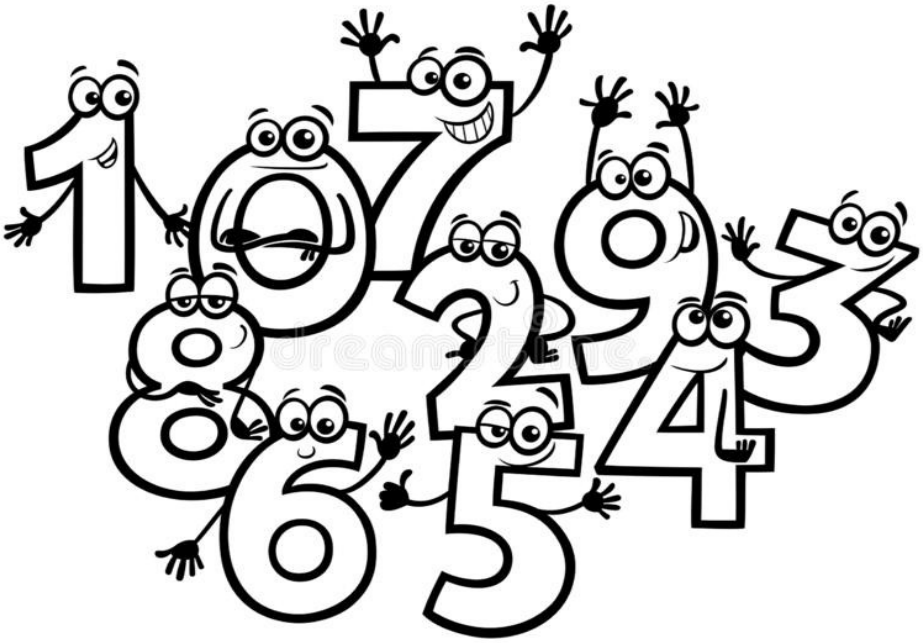

Bateko eta hamarrekoak kondaturik, zonbat diren idatz ezan/k.

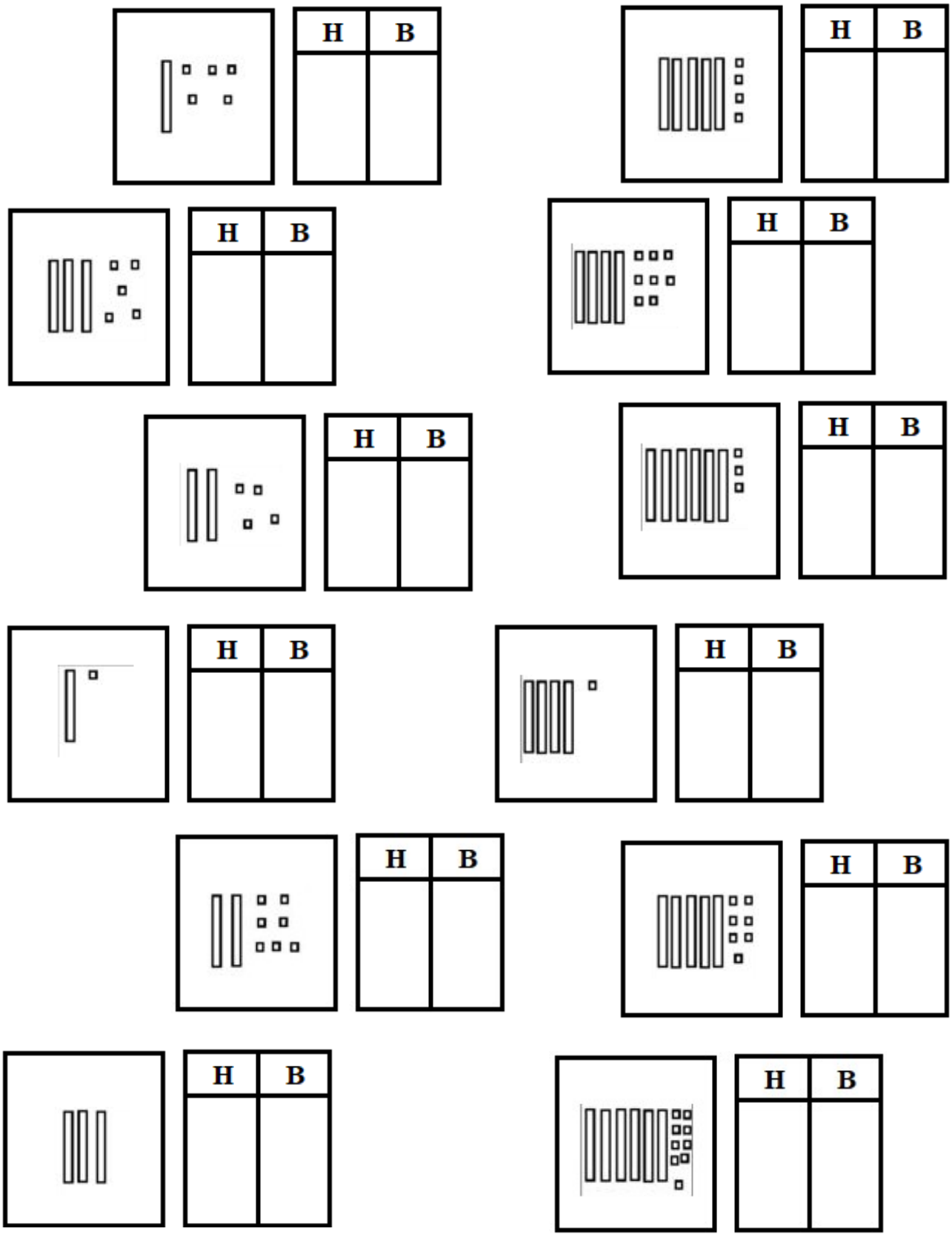

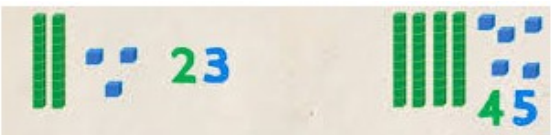

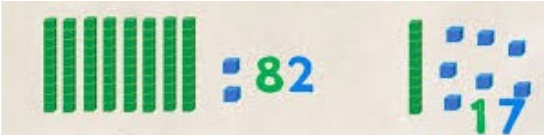