Izena:.....

Zoin zenbaki da aitzin?

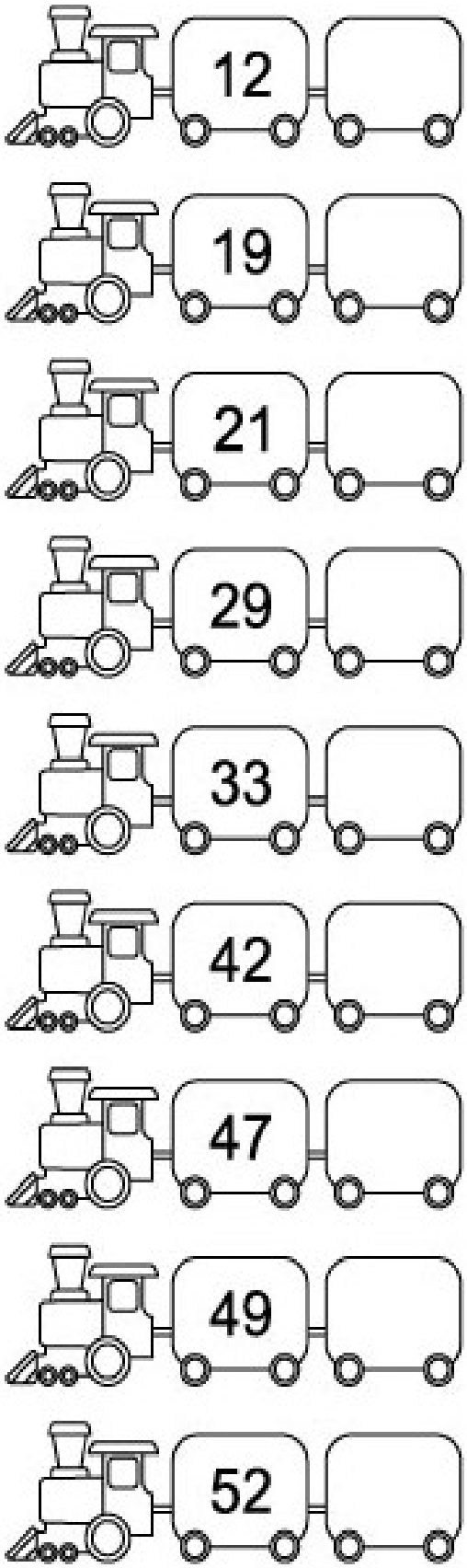

Zoin zenbaki da ondotik?

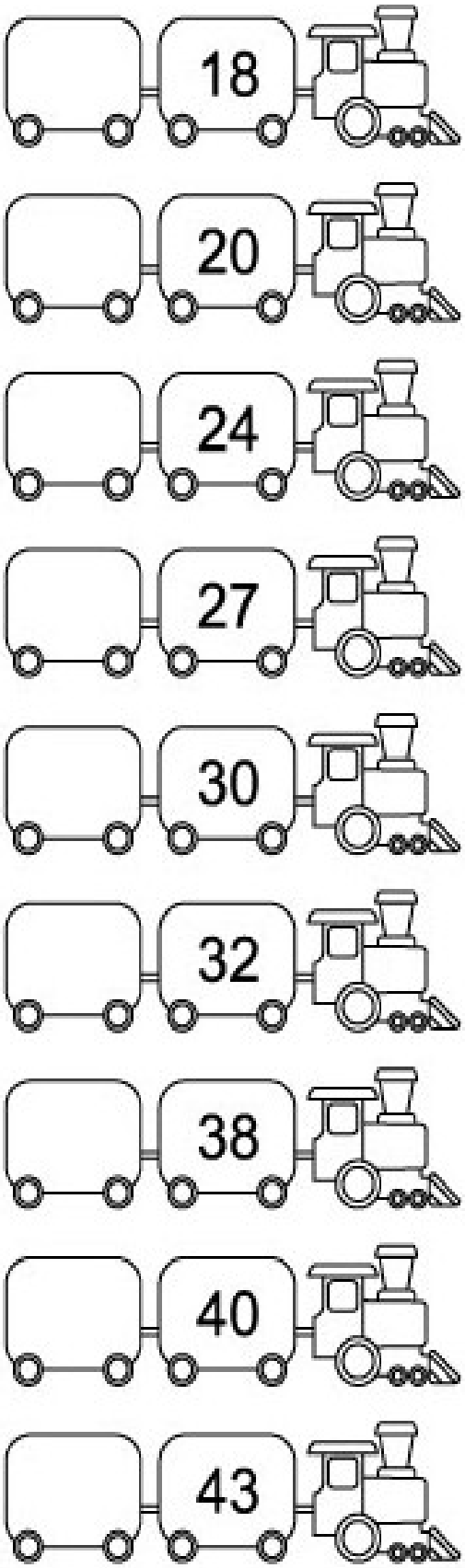

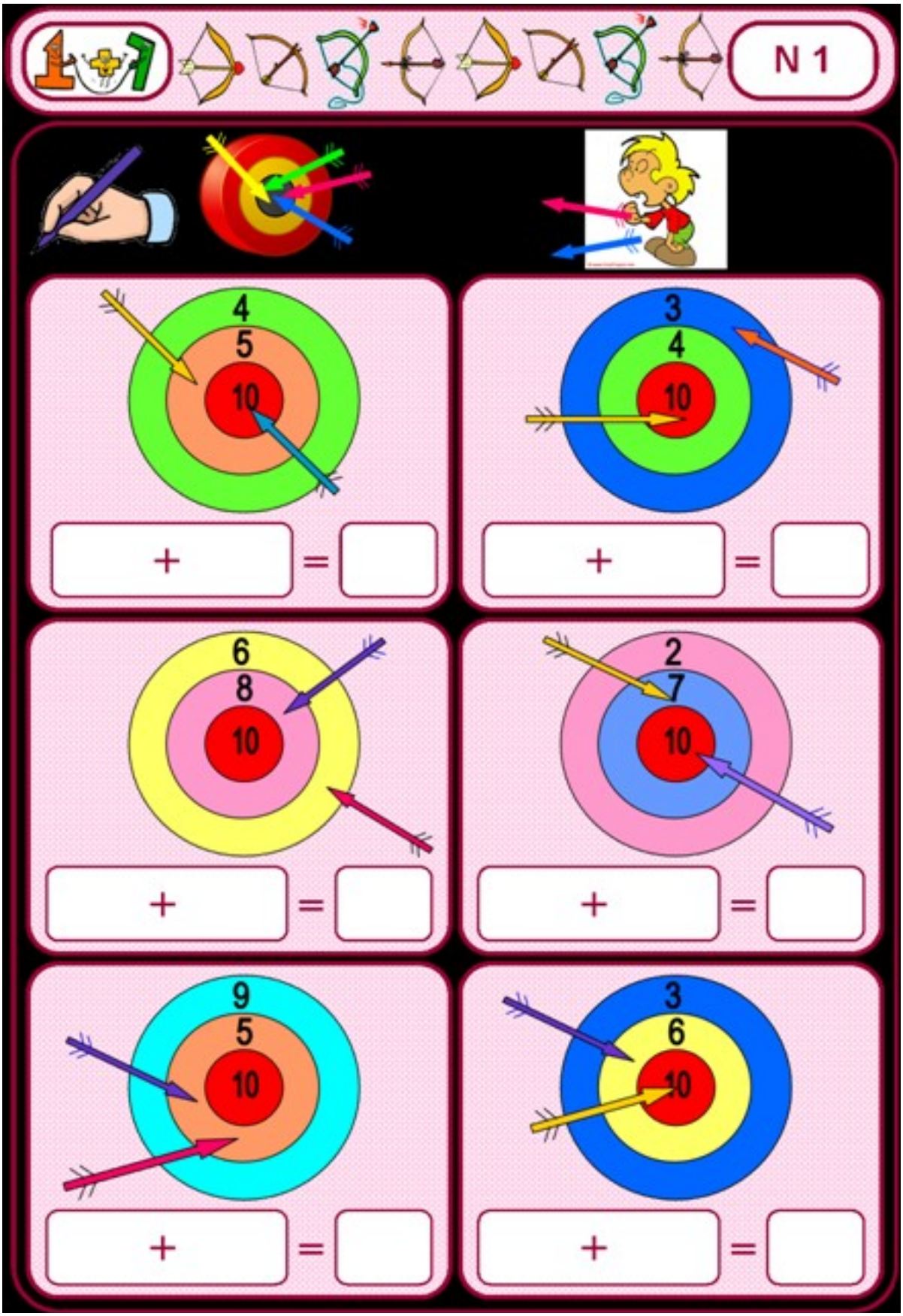

Zonbat pundu lortu ditu?
Gehiketa idatz eta emaitza kalkula ezan/k.

ZER ZENBAKI ERAKUTSIA DA?

1)

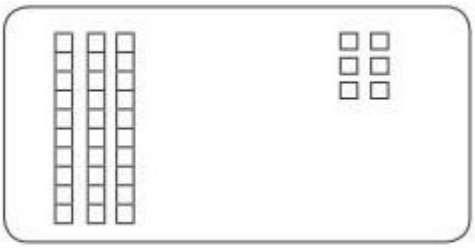

HAMARREKOAK	BATEKOAK

2)

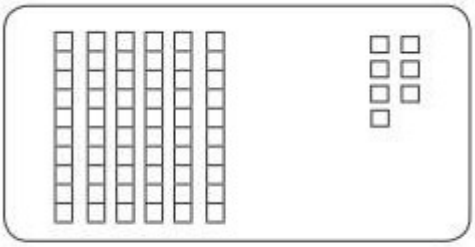

HAMARREKOAK	BATEKOAK

3)

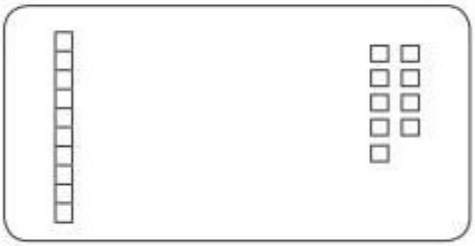

HAMARREKOAK	BATEKOAK

4)

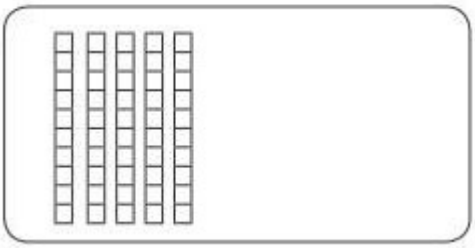

HAMARREKOAK	BATEKOAK

Lau zenbaki horiek ttipienetik haundienera berridatz itzan/k.

….....

….....

….....

….....

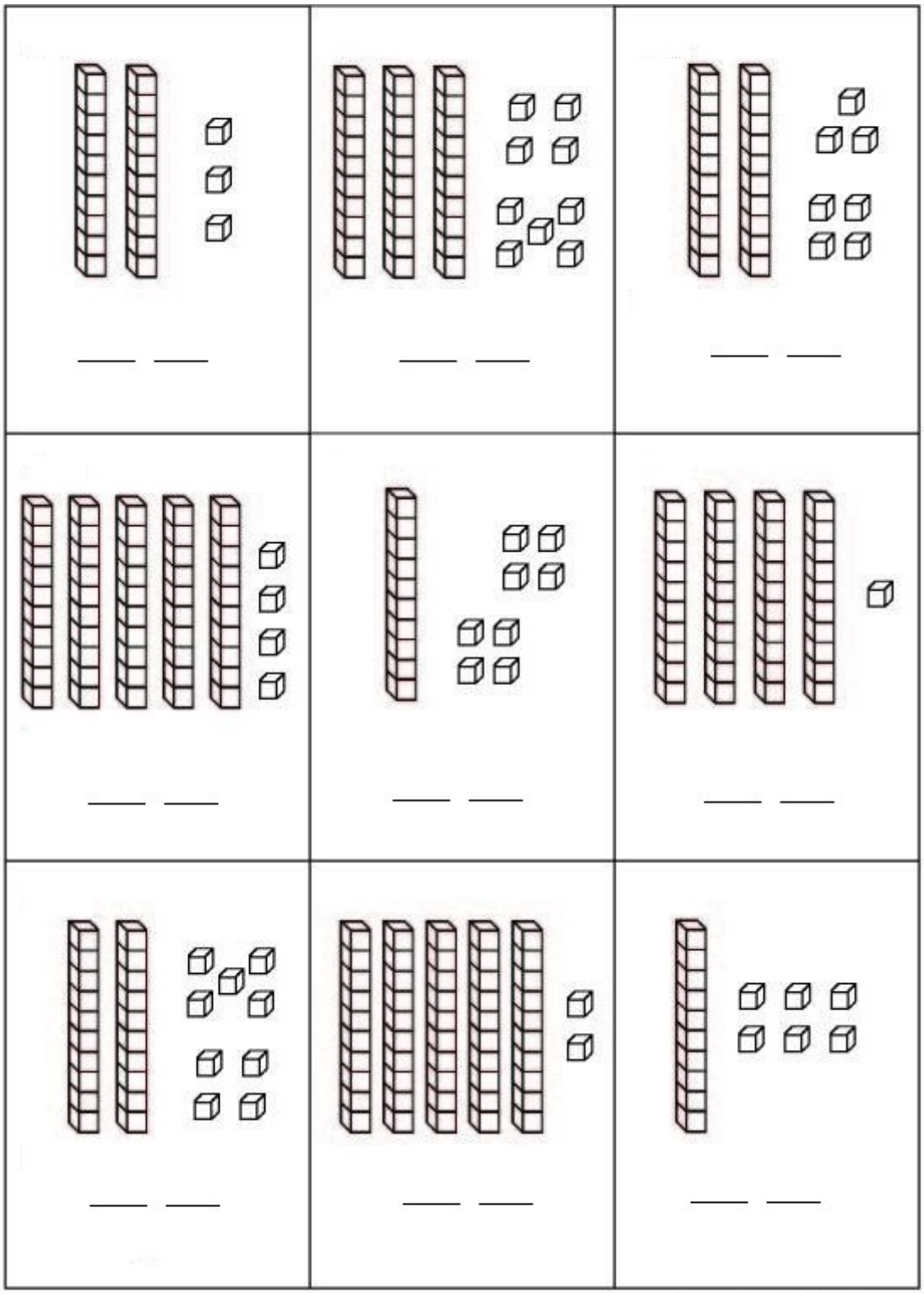

Hamarreko eta batekoek erakusten duten kopurua idatz ezan/k.

Zenbaki hauek haundienetik ttipienera berridatz itzan/k.

1-..... 4--.....

2--..... 5-.....

3--..... 6-.....