IZENA:.....

Gehitu kolore desberdinetako txitxak jakiteko zenbat diren osotara

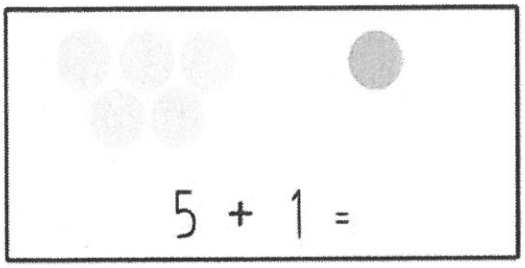

5 + 1 =

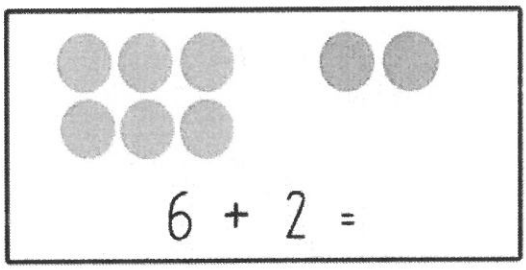

6 + 2 =

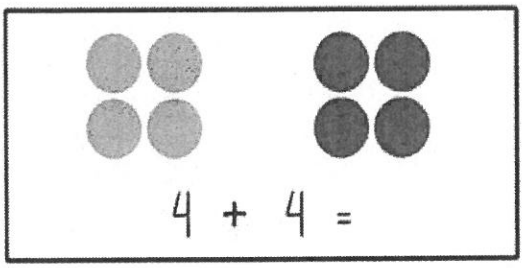

4 + 4 =

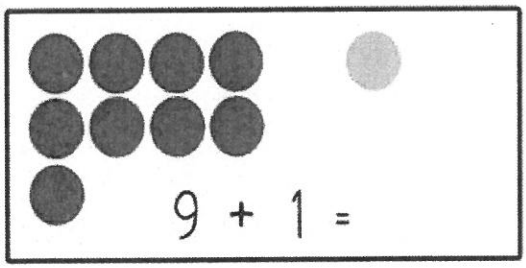

9 + 1 =

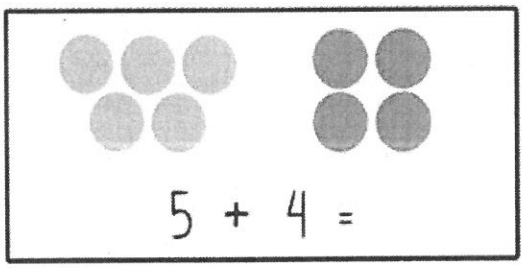

5 + 4 =

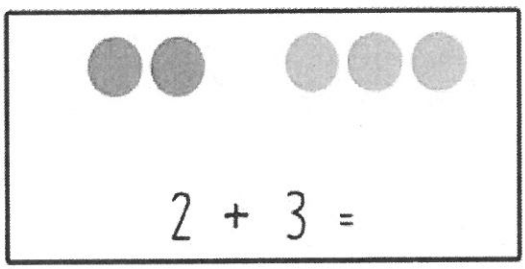

2 + 3 =

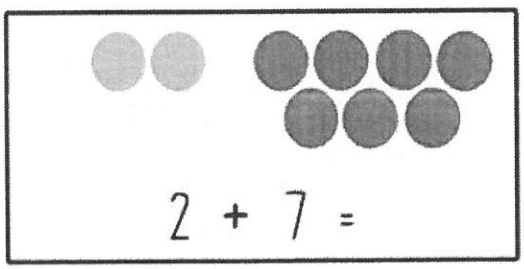

2 + 7 =

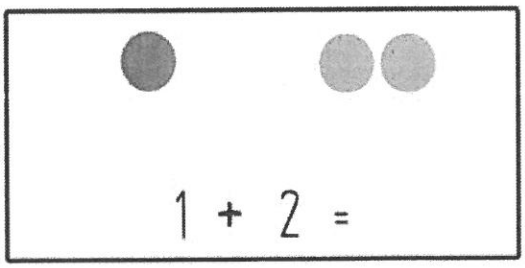

1 + 2 =

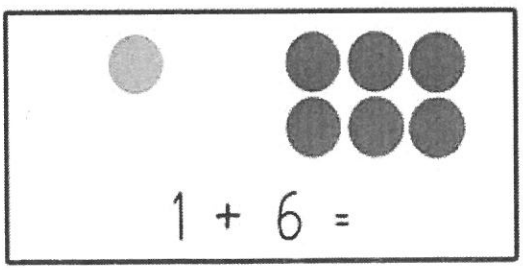

1 + 6 =

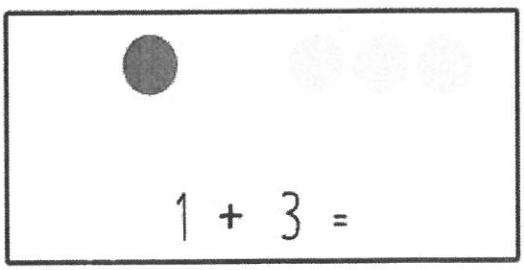

1 + 3 =

IZENA:.....

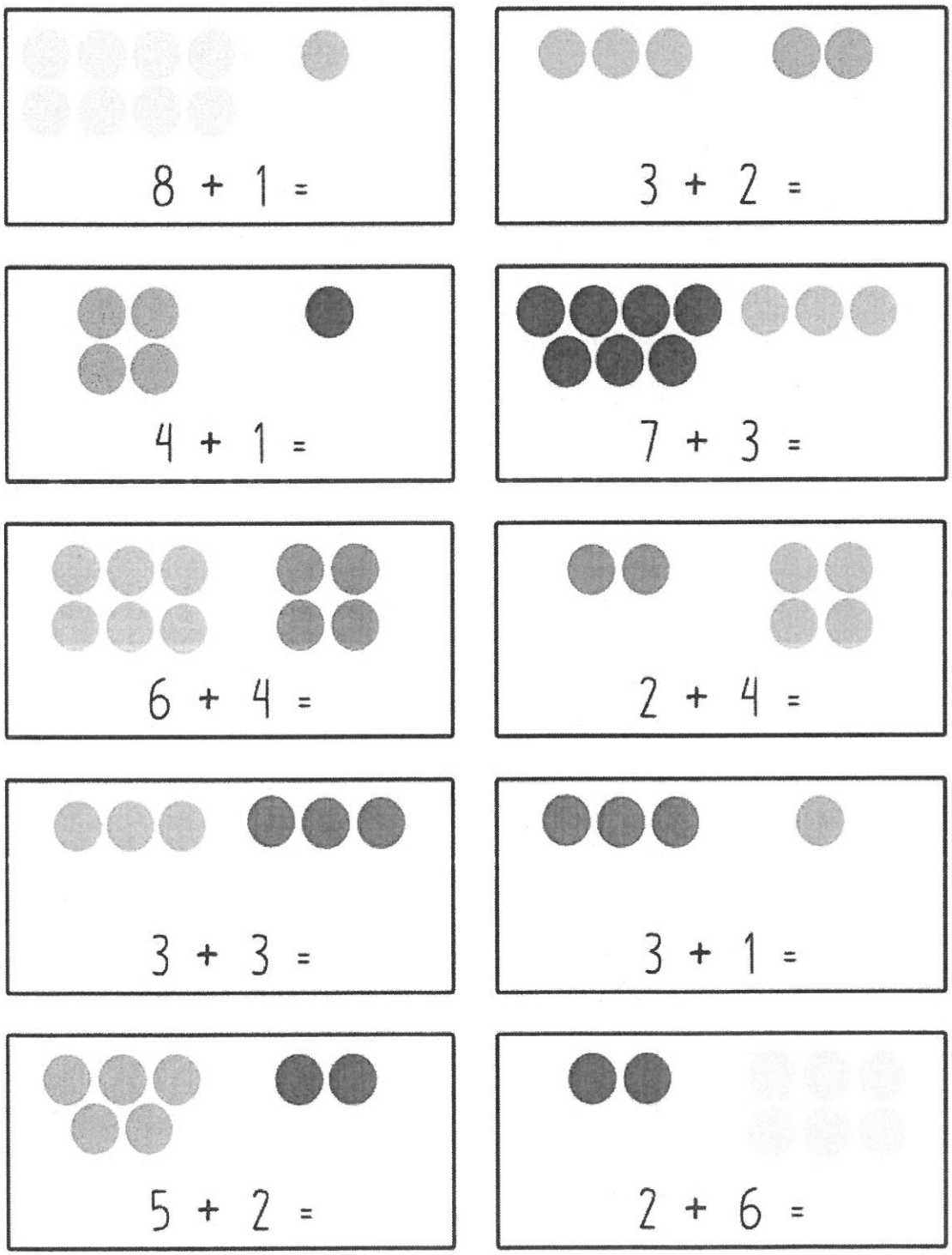

Gehitu kolore desberdinetako txitxak jakiteko zenbat diren osotara